Instructions

Answers

This means write down your answer or show your working and your answer.

Calculators

You **must not** use a calculator in this test.

1. A shop kept a tally chart to show what flavours of milk shake they sold.

	Number of children	**Number of adults**
chocolate	卌 卌 卌 ||	卌 卌 |||
strawberry	卌 卌 ||	卌 卌
vanilla	卌 卌	卌 卌 | 卌 卌
lemon	||	卌
orange	卌 ||||	|

(a) How many **children** bought an **orange** milk shake?

✎ . . . . . .

. . . .
1 mark

(b) **Altogether**, how many people bought a **strawberry** milk shake?

✎ . . . . . .

. . . .
1 mark

(c) How many **more adults than children** bought a **vanilla** milk shake?

✎ . . . . . .

. . . .
1 mark

(d) How many **more children than adults** bought a **chocolate** milk shake?

✎ . . . . . .

. . . .
1 mark

2.

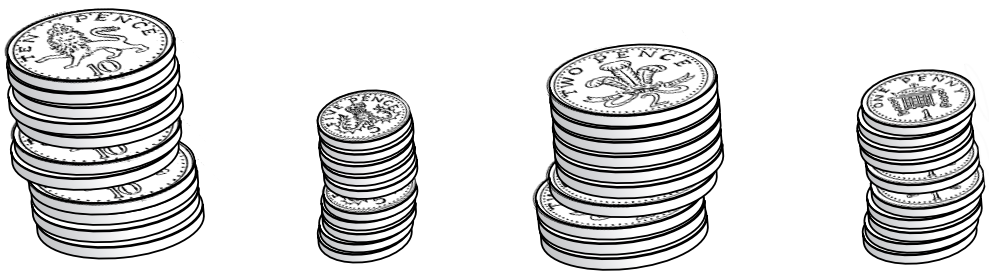

Can you make the totals in the table with exactly **three** coins?

For each total, show what the three coins could be.
Put a cross (✘) if the total is **not** possible with exactly three coins.

Total	What the three coins could be		
10p	✘		
11p	5p	5p	1p
12p			
13p	10p	2p	1p
14p			
15p			
16p			
17p			
18p			

. . . .

. . . .

. . . .

3 marks

3. Look at this time interval.

time		time
10 : 20	+ 10 minutes →	10 : 30

Fill in the **missing times**.

(a)

time		time
7 : 20	+ 35 minutes →	. . . . .

. . . .
1 mark

(b)

time		time
6 : 27	+ . . . . . minutes →	7 : 00

. . . .
1 mark

(c)

time		time
. . . . .	+ 40 minutes →	15 : 00

. . . .
1 mark

4. Calculate

52 − 38 = ...
1 mark

259 + 386 = ...
1 mark

36 × 4 = ...
1 mark

135 ÷ 5 = ...
1 mark

5. Here is a calendar for the last 4 months of the year 2000

September

M		4	11	18	25
T		5	12	19	26
W		6	13	20	27
T		7	14	21	28
F	1	8	15	22	29
S	2	9	16	23	30
S	3	10	17	24	

October

M		2	9	16	23	30
T		3	10	17	24	31
W		4	11	18	25	
T		5	12	19	26	
F		6	13	20	27	
S		7	14	21	28	
S	1	8	15	22	29	

November

M		6	13	20	27
T		7	14	21	28
W	1	8	15	22	29
T	2	9	16	23	30
F	3	10	17	24	
S	4	11	18	25	
S	5	12	19	26	

December

M		4	11	18	25
T		5	12	19	26
W		6	13	20	27
T		7	14	21	28
F	1	8	15	22	29
S	2	9	16	23	30
S	3	10	17	24	31

(a) **What day** of the week is **December 26th**, 2000?

✎ . . . . . .

. . . .
1 mark

(b) A festival starts on the **5th Saturday** in **September**.
What date in September is that?

✎ . . . . . .

. . . .
1 mark

(c) **How many days** are there **altogether** in the last 4 months of the year 2000?

✎ . . . . . .

. . . .
1 mark

6. Here is the 65 times table.

1	×	65	=	65
2	×	65	=	130
3	×	65	=	195
4	×	65	=	260
5	×	65	=	325
6	×	65	=	390
7	×	65	=	455
8	×	65	=	520
9	×	65	=	585
10	×	65	=	650

(a) Use the 65 times table to help you fill in the missing numbers.

65 × 5 = ...
1 mark

390 ÷ 65 = ...
1 mark

12 × 65 = ...
1 mark

20 × 65 = ...
1 mark

(b) Use the 65 times table to help you work out 16 × 65

Show how you do it.

✎

16 × 65 = ...

. . . .

. . . .

2 marks

7. (a) The diagram shows spinner A and spinner B.

A

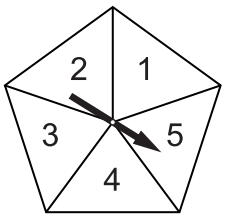

B

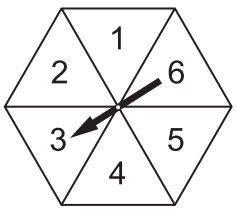

Which spinner gives you the best chance to get **1**?

Tick (✓) your answer.

✎ spinner A ☐ spinner B ☐ doesn't matter ☐

Explain **why** you chose that answer.

✎

. . . .
1 mark

(b) Here are two different spinners.

The spinners are the same shape but different sizes.

C

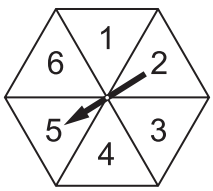

D

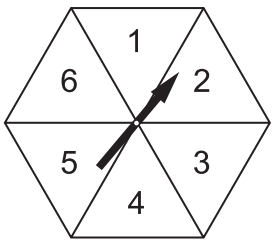

Which spinner gives you the best chance to get **3**?

Tick (✓) your answer.

✎ spinner C ☐ spinner D ☐ doesn't matter ☐

Explain **why** you chose that answer.

✎

. . . .
1 mark

(c)

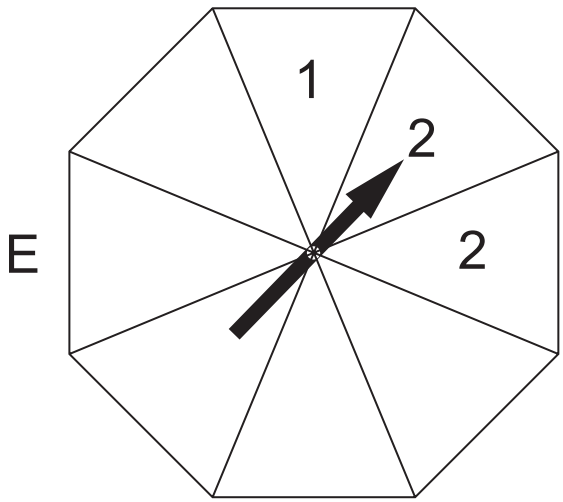

Each section of spinner E is the same size.

Fill in numbers on spinner E so that **both** of these statements are true.

It is **equally likely** that you will spin **3** or **2**

It is **more likely** that you will spin **4** than **2**

. . . .

. . . .

2 marks

8.

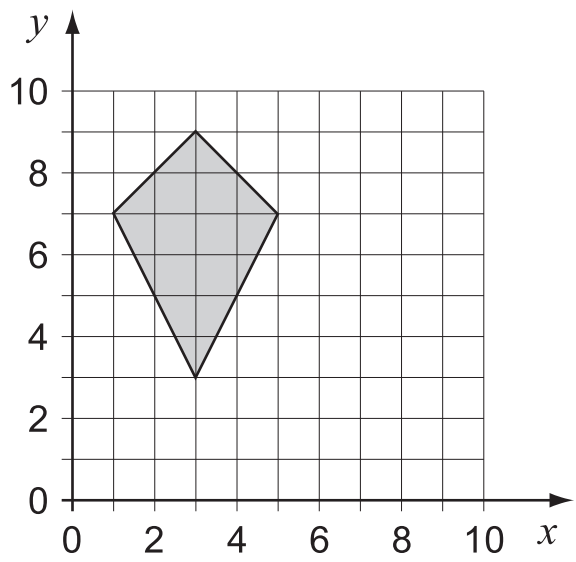

Look at the shaded shape.

(a) **Two** statements below are correct.
Tick the correct statements.

✎ The shape is a **quadrilateral**. ☐

The shape is a **trapezium**. ☐

The shape is a **pentagon**. ☐

The shape is a **kite**. ☐

The shape is a **parallelogram**. ☐

1 mark

(b)

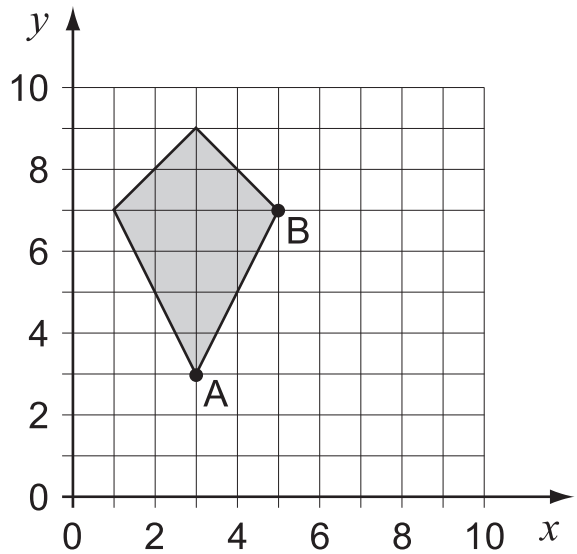

What are the co-ordinates of point **B**?

✎ (,)

1 mark

(c)

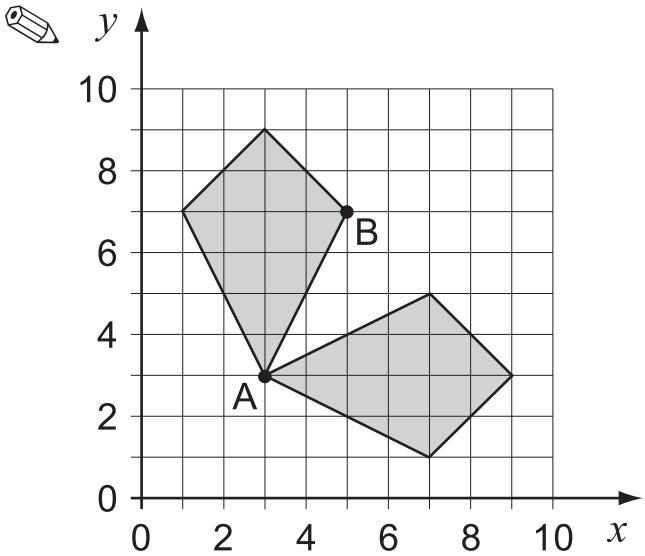

The shape is **reflected** in a mirror line.

Point A stays in the same place.

Where is point **B** reflected to?

Put a cross on the grid to show the correct place.

1 mark

(d)

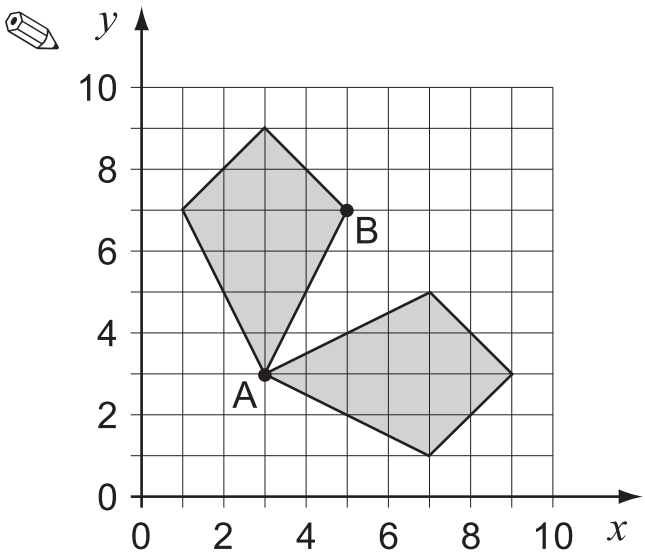

Now the shape is **rotated**.

Point A stays in the same place.

Where is point **B** rotated to?

Put a cross on the grid to show the correct place.

1 mark

9. Mark and James have the same birthday.

They were born on 15th March in different years.

(a) Mark will be **12** years old on 15th March, **2001**

How old will he be on 15th March, **2010**?

✎ . . . . . years old . . . .
1 mark

(b) In what year was Mark born?

✎ . . . .
1 mark

(c) James will be **half** of Mark's age on 15th March, 2001

In what year was James born?

✎ . . . .
1 mark

10. A pupil recorded how much rain fell on 5 different days.

Results:

	Amount in cm
Monday	0.2
Tuesday	0.8
Wednesday	0.5
Thursday	0.25
Friday	0.05

(a) Fill in the gaps with the correct day.

The **most** rain fell on . . . . . .
1 mark

The **least** rain fell on . . . . . .
1 mark

(b) How much **more** rain fell on Wednesday than on Thursday?

cm
1 mark

(c) How much rain fell altogether on **Monday**, **Tuesday** and **Wednesday**?

cm
1 mark

Now write your answer in millimetres.

mm
1 mark

11.

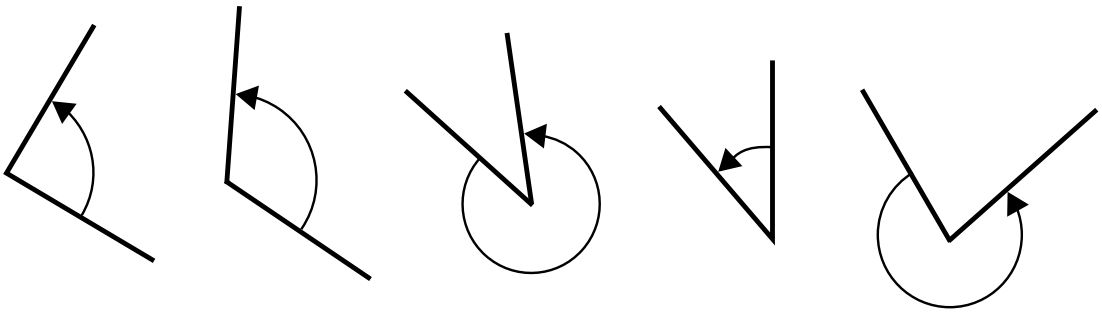

Look at these angles.

angle P angle Q angle R angle S angle T

(a) One of the angles measures **120°**

Write its letter.

✎ . . . . . .

. . . .
1 mark

(b) Complete the drawing below to show an angle of **157°**

Label the angle 157°

✎

. . . .

. . . .
2 marks

(c) 15 pupils measured two angles.

Here are their results.

Angle A

Angle measured as	Number of pupils
36°	1
37°	2
38°	10
39°	2

Angle B

Angle measured as	Number of pupils
45°	5
134°	3
135°	4
136°	3

Use the results to decide what each angle is most likely to measure.

Angle **A** is . . . . . °

How did you decide?

. . . .
1 mark

Angle **B** is . . . . . °

How did you decide?

. . . .
1 mark

12.

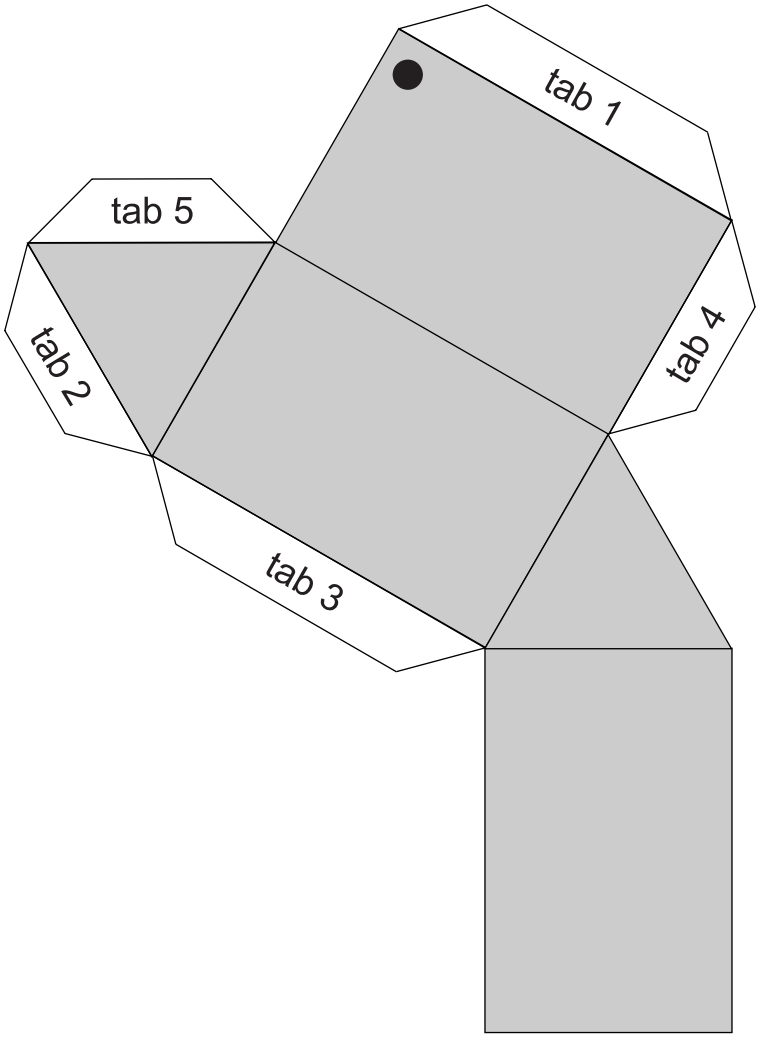

The sketch shows the net of a triangular prism.

The net is folded up and glued to make the prism.

(a) Which edge is **tab 1** glued to?
On the diagram, label this edge A

. . . .
1 mark

(b) Which edge is **tab 2** glued to?
Label this edge B

. . . .
1 mark

(c) The corner marked ● meets two other corners.
Label these two other corners ●

. . . .
1 mark

13.

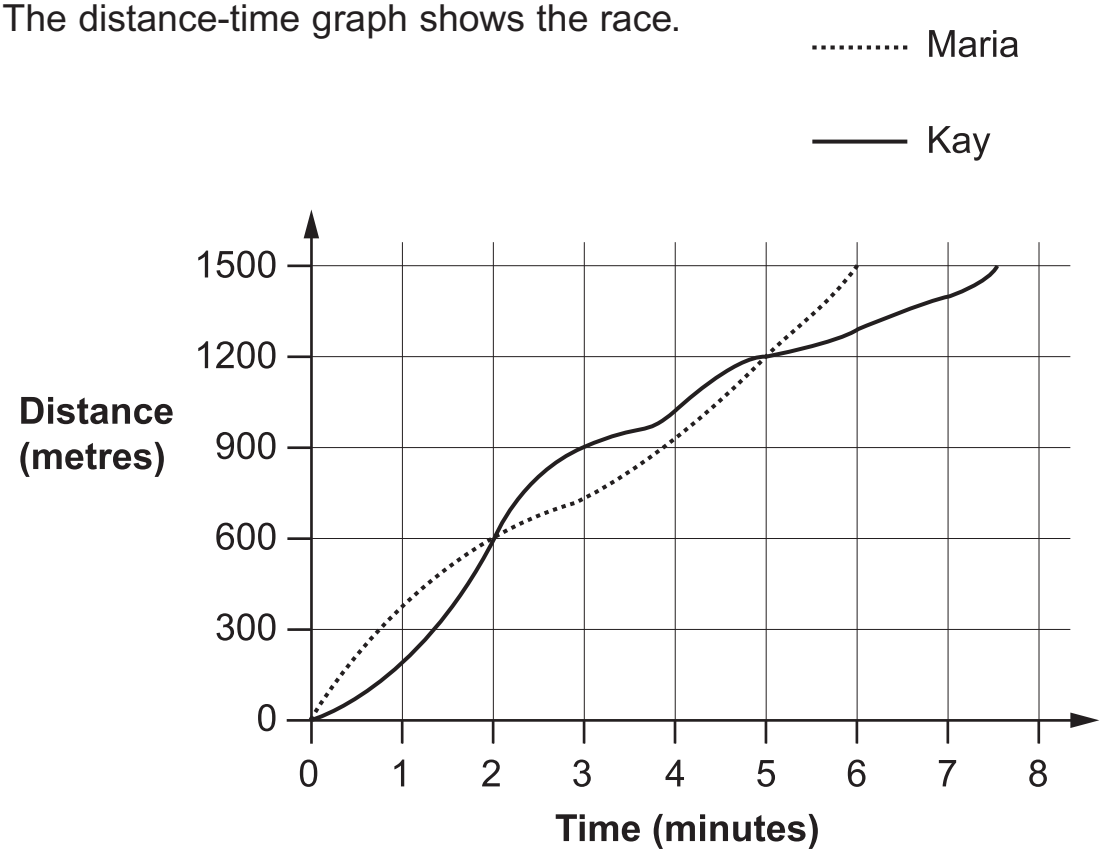

Maria and Kay ran a 1500 metres race.

The distance-time graph shows the race.

Use the graph to help you fill in the gaps in this report of the race.

✎ Just after the start of the race, Maria was in the lead.

At 600 metres, Maria and Kay were level.

Then Kay was in the lead for . . . . . minutes.

At . . . . . metres, Maria and Kay were level again. . . . .

. . . . . won the race. . . . .
2 marks

Her total time was . . . . . minutes.

. . . . . finished . . . . . minutes later. . . . .
1 mark

14. The table shows some percentages of amounts of money.

	£10	**£30**	**£45**
5%	50p	£1.50	£2.25
10%	£1	£3	£4.50

You can use the table to help you work out the missing numbers.

15% of £30 = £ . . . .
1 mark

£6.75 = 15% of £ . . . .
1 mark

£3.50 = ... % of £10 . . . .
1 mark

25p = 5% of £ . . . .
1 mark

15.

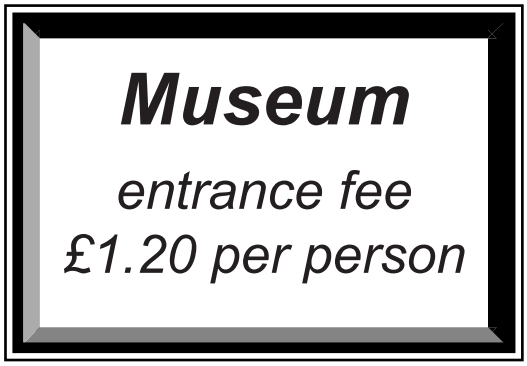

(a) **240 people** paid the entrance fee on Monday.

How much money is that altogether?

Show your working.

£

. . . .

. . . .

2 marks

(b) The museum took **£600** in entrance fees on Friday.

How many people paid to visit the museum on Friday?

Show your working.

. . . .

. . . . . people

. . . .

2 marks

16. Write each expression in its simplest form.

$7 + 2t + 3t$

✎ . . . . . .

. . . .
1 mark

$b + 7 + 2b + 10$

✎ . . . . . .

. . . .
1 mark

END OF TEST