Question	Support	Answer
1		
2		
3		
4	£17.50	
5	198.7 ÷ 4.98	
6		
7	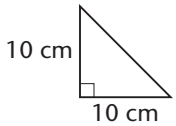	
8	$y \times y \times y$	
9	$3k = 18$	
10	19, 21, 23, 37	

Key Stage 3 Strategy | DfES 0937-2004 G | © Crown copyright 2004

Question	Support	Answer
1		
2	0.3	
3		
4	£1.95	
5	59.7 ÷ 2.97	
6		
7		
8	$6ab$	
9	$3x + 2$ $6x + 4$	
10	60, 40, 10, 10	

Key Stage 3 Strategy | DfES 0937-2004 G | © Crown copyright 2004

Question	Support	Answer
1		
2		
3		
4	£1.99	
5	502 49	
6		
7		
8	$6k + 3m + k + 2m$	
9	$4k + 2n$ 82	
10	0, 0, 2, 4, 9	

Key Stage 3 Strategy | DfES 0937-2004 G | © Crown copyright 2004

Question	Support	Answer
1		
2	$\frac{2}{5}$	
3		
4	£44 8	
5	50.6 0.49	
6		
7	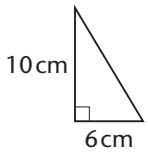	
8		
9	$x - 1 = 45$	
10	48, 49, 50, 53	

Key Stage 3 Strategy | DfES 0937-2004 G | © Crown copyright 2004

Question	Support	Answer
1		
2		
3		
4	£500 25	
5	$(80.18 \times 9.89) \div 1.96$	
6	0.3 ft 3 ft 30 ft 300 ft	
7	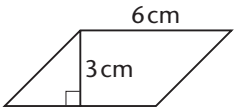	
8		
9	$m + 7 = t$	
10	$a = 6$ $b = 11$	

Key Stage 3 Strategy | DfES 0937-2004 G | © Crown copyright 2004

Question	Support	Answer
1	$14 \times 39 = 546$	
2		
3		
4		
5	8.37	
6		
7	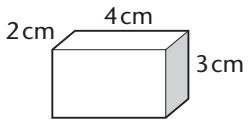	
8	$26 - 2n = 8$	
9		
10	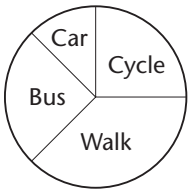	

Key Stage 3 Strategy | DfES 0937-2004 G | © Crown copyright 2004

Question	Support	Answer
1	$18 \times 70 = 1260$	
2		
3		
4		
5	135.769	
6	6:15	
7	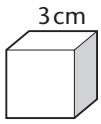	
8	$5y = 3y + 8$	
9	0.1	
10	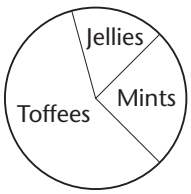	

Key Stage 3 Strategy | DfES 0937-2004 G | © Crown copyright 2004

Question	Support	Answer
1	$28 \times 16 = 448$	
2	£60	
3	201 298	
4		
5	$48.14 \div 5.91$	
6	9:50 10:15	
7	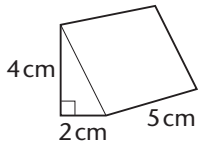	
8	$x^2 = 9$	
9		
10	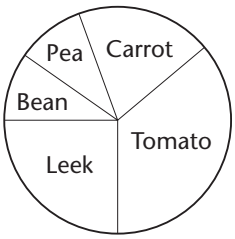	

Key Stage 3 Strategy | DfES 0937-2004 G | © Crown copyright 2004

Question	Support	Answer
1	$17 \times 38 = 646$ $6460 \div 17$	
2		
3		
4		
5		
6	45 10:20	
7	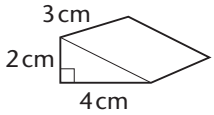	
8	$x^2 = x$	
9	$\frac{1}{13}$	
10	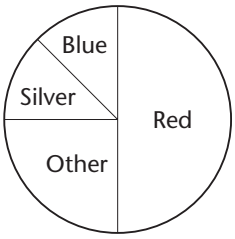	

Key Stage 3 Strategy | DfES 0937-2004 G | © Crown copyright 2004

Question	Support	Answer
1	$19 \times 340 = 6460$	
2	1.25	
3	£5 £5.25	
4	3.8, 1.2, 3.8, 1.2	
5	28 km	
6 .	80	
7	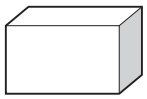	
8	$2j + k = 22$	
9	$\frac{5}{36}$	
10	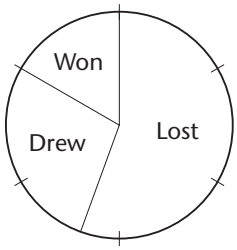	

Key Stage 3 Strategy | DfES 0937-2004 G | © Crown copyright 2004

Question	Support	Answer
1		
2	£290	
3		
4	$7 \times (3 + 4)$	
5	3 : 4 £150	
6		
7		
8	$2x + 1$	
9.		
10		

Key Stage 3 Strategy | DfES 0937-2004 G | © Crown copyright 2004

Question	Support	Answer
1		
2	£70	
3		
4	15 – (3.9 + 6.1)	
5	3 : 5	
6		
7		
8	$2(m + 1)$	
9		
10	$d^2 = 2c + 9$	

Key Stage 3 Strategy | DfES 0937-2004 G | © Crown copyright 2004

Question	Support	Answer
1		
2	15%	
3		
4	34.2 ÷ (7.2 + 2.8)	
5	3 : 5 21	
6		
7		
8	$b = 9a - 18$	
9	100 pupils 60 boys	
10		

Key Stage 3 Strategy | DfES 0937-2004 G | © Crown copyright 2004

Question	Support	Answer
1		
2	$2\frac{1}{2}\%$ £10	
3		
4	0.4	
5	1 cm 10 km	
6	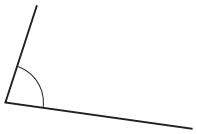	
7		
8	$h = \frac{7m}{2}$	
9		
10	11, 12 12, 13 13, 14 14, 15 15, 16	

Key Stage 3 Strategy | DfES 0937-2004 G | © Crown copyright 2004

Question	Support	Answer
1		
2	51% £26.22	
3		
4	£20 £3.95	
5	68 dollars £40	
6	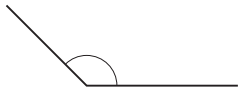	
7	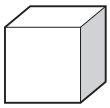	
8	$(n + 2)^2$	
9		
10	29 cm^2	

Key Stage 3 Strategy | DfES 0937-2004 G | © Crown copyright 2004